NAME _____ DATE _____

SOLID GEOMETRY FIGURES

Which attributes are common in the following figures.

Example:

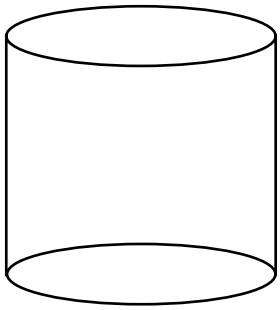

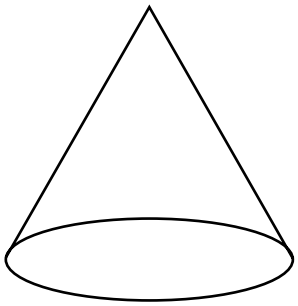

At least one side is a circle.

1)

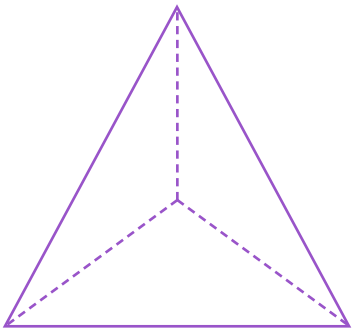

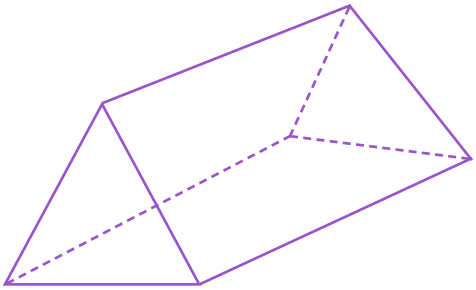

_____

2)

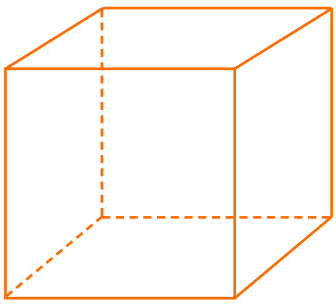

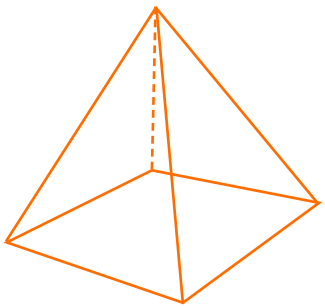

_____

edubuzzkids.com © 2013. All Rights Reserved.